SOME IDEAS ON CREATING ASSESSMENT TOOLS FOR GEOGRAPHY

Tapasya Saha

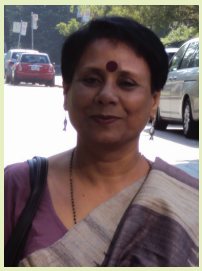

As a Geography teacher one can use various stimulations to assess a student's understanding of skills and concepts in Geography. The following tools assess the concepts of observation and identification, understanding weather and seasons, making graph, creating symbols and making a legend and map pointing.

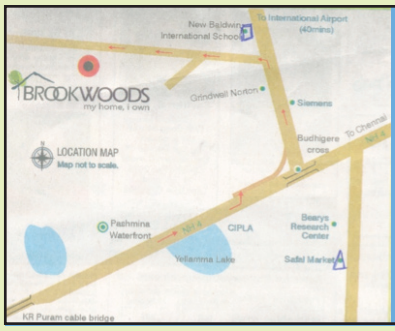

Q1. This is a cutting from the newspaper which shows the location of a new campus developed by Brook woods construction company.

Look at the sketch map given and create a legend that would help to read the map.

The legend should have symbols for the following:

Flyover, water bodies, the location of the site, market, school

Q2. Study the Weather Report and answer the following questions:

a) What is the direction of movement of the Jet Stream? Name the main cities over which it flows.

b) Name the places experiencing frontal rainfall.

c) Which area is experiencing rainfall with lightning?

d) What is the Normal high and normal low temperature of the day?

e) For how many hours does this region experience sunlight? Give a reason.

f) Why do you think the Lake region and the Las Vegas region have high pressure while the eastern coastal regions have Low Pressure?

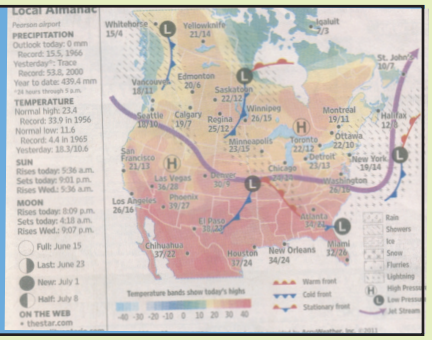

A

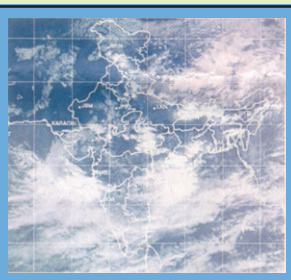

B

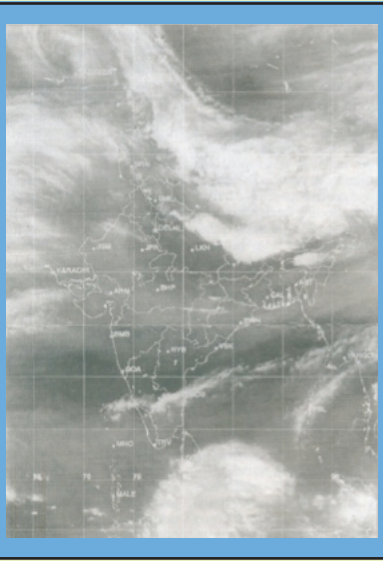

C

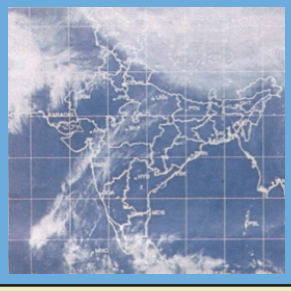

Q3.

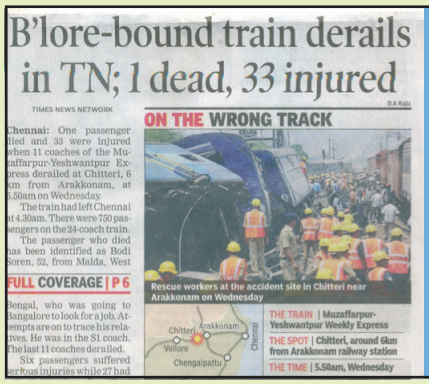

Look closely at the three maps of India with cloud cover, and answer the following questions:

a) Which map shows the summer season?

b) Which one shows the monsoon season?

B'lore-bound train derails in TN; 1 dead, 33 injured

TIMES NEWS NETWORK

Chennai: One passenger died and 33 were injured when 11 coaches of the Muzaffarpur-Yeshwantpur Express derailed at Chitteri, 6 km from Arakkonam, at 5.50am on Wednesday.

The train had left Chennai at 4.30am. There were 750 passengers on the 24-coach train.

The passenger who died has been identified as Bodi Soren, 32, from Malda, West Bengal, who was going to Bangalore to look for a job. Attempts are on to trace his relatives. He was in the S1 coach. The last 11 coaches derailed.

Six passengers suffered serious injuries while 27 had

FULL COVERAGE | P 6

ON THE WRONG TRACK

B.A Raju

Rescue workers at the accident site in Chitteri near Arakkonam on Wednesday

Chitteri, Arakkonam, Vellore, Chengalpattu, Chennai

THE TRAIN | Muzaffarpur-Yeshwantpur Weekly Express

THE SPOT | Chitteri, around 6km from Arakkonam railway station

THE TIME | 5.50am, Wednesday

Q4.

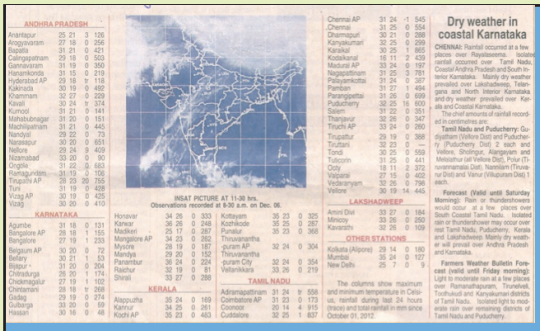

Look closely at the picture and read the highlighted news and also look at the map. Now answer the following questions:

a) Why are some people wearing orange jackets and yellow helmets? Who are they?

b) Locate the places named Muzaffarpur in Bihar, Yeshwantpur/Bangalore, Chennai, Vellore, Arakkonam and Chitteri.

c) With the help of an atlas draw the route of the 'Muzaffarpur-Yeshwantpur' Weekly Express from Chennai to Muzaffarpur (in Bihar).

Dry weather in coastal Karnataka

A

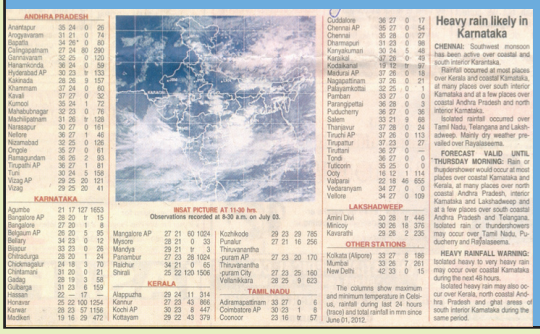

Heavy rain likely in Karnataka

B

Q5. Study these two weather report and answer the following:

a) Give reasons for the two statement -'Dry weather in coastal Karnataka' and ' Heavy rain likely in Karnataka'.

b) What are the features of weather?

c) What is the need for printing weather reports everyday in the newspaper?

d) What changes would you have made in your daily routine if the report predicted," very heavy thunderstorm followed heavy rainfall in the afternoon".

e) Show the maximum temperature of both the months with the help of multiple bar for the following places: (first colum shows the maximum temperature in degree celcius)

1. Anantapura in Andhra Pradesh. 2. Agumbe in Karnataka. 3. Alappuzha in Kerala. 4. Coonoor in TamilNadu. 5. Karavathi in Lakshadwip. 7. Kolkata. 8. Delhi 9. Mumbai.

Tapasya *is presently associated with the School Core Team at the Azim Premji Foundation. She has a Geography teaching experience, for high-school grades, of about 14 years. She can be contacted at tapasya@azimpremjifoundation.org*